Cambridge International AS & A Level

Cambridge International Examinations
Cambridge International Advanced Subsidiary and Advanced Level

GEOGRAPHY **9696/13**

Paper 1 Core Geography **May/June 2014**

INSERT

3 hours

2670311260-I

READ THESE INSTRUCTIONS FIRST

This Insert contains all the Figures and the Table referred to in the questions.

This document consists of **7** printed pages and **1** blank page.

DC (CW/SW) 81508/3
© UCLES 2014

CAMBRIDGE International Examinations

[Turn over

https://xtremepape.rs/

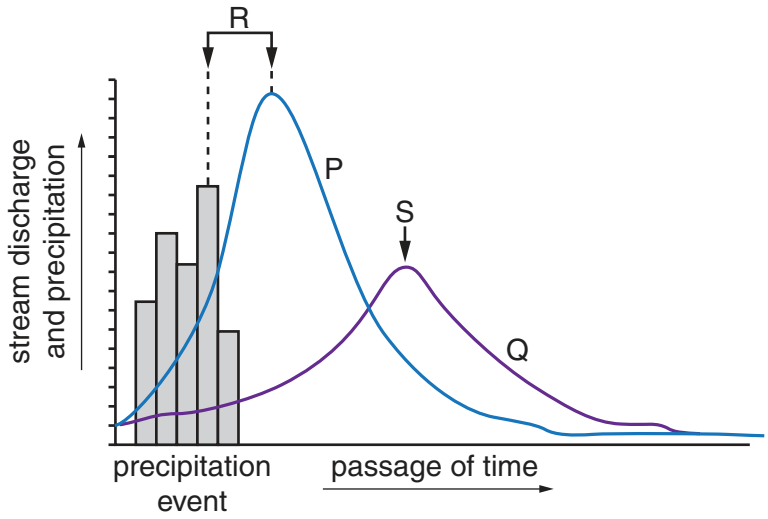

Fig. 1A for Question 1

Storm hydrographs for two drainage basins

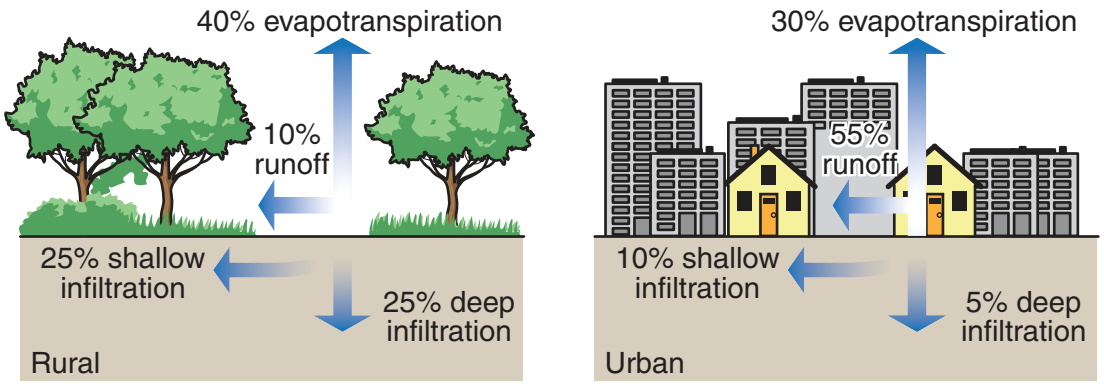

Fig. 1B for Question 1

Precipitation pathways in two drainage basins

https://xtremepape.rs/

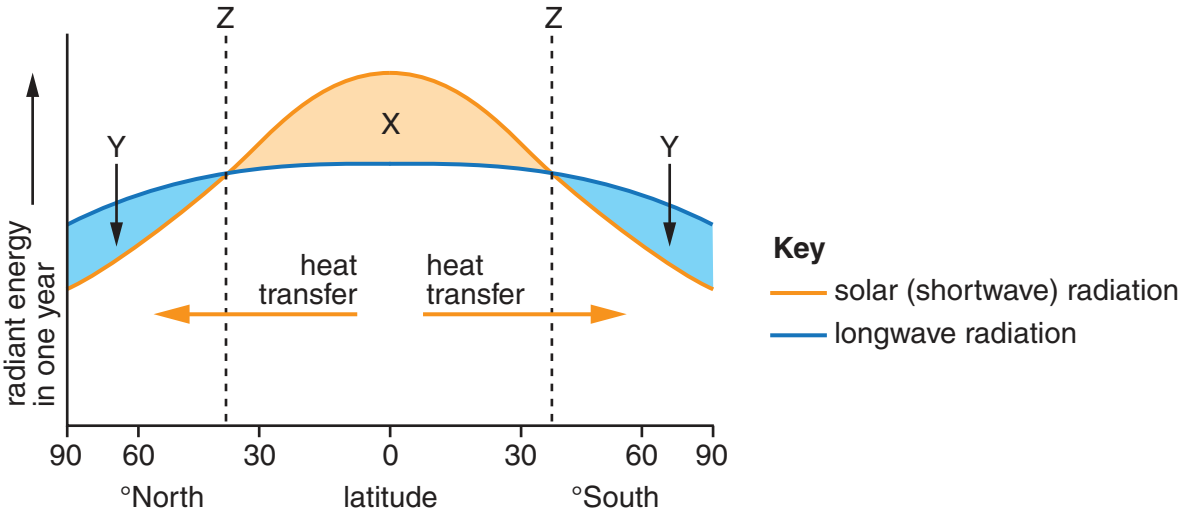

Fig. 2A for Question 2

The Earth's radiation balance for one year

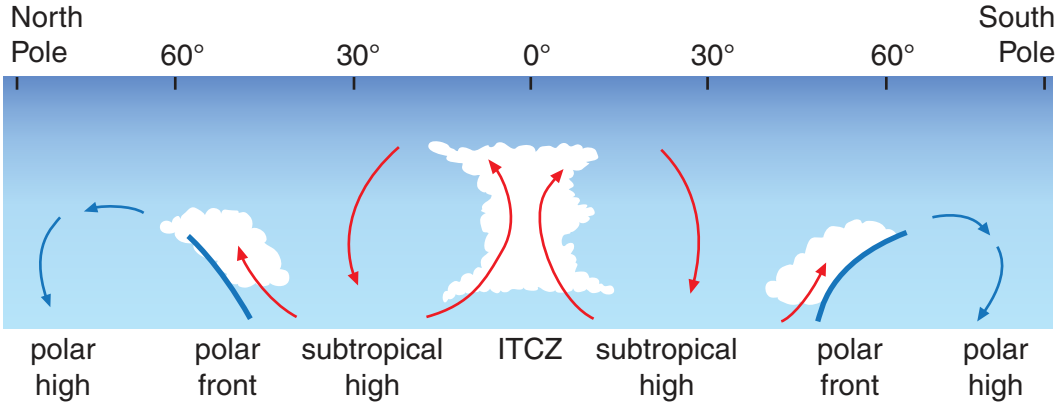

Fig. 2B for Question 2

A model of atmospheric circulation

https://xtremepape.rs/

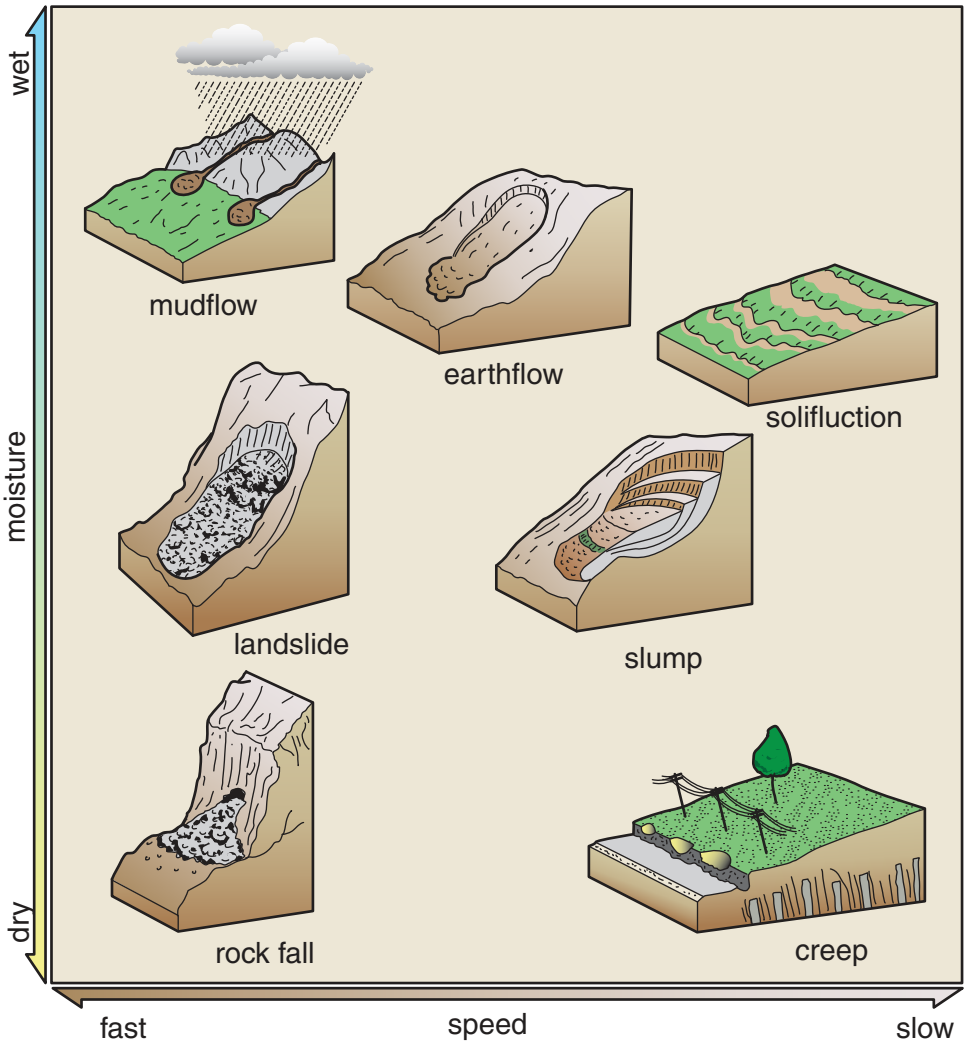

Fig. 3 for Question 3

The relationship between moisture conditions, speed and the type of mass movement

https://xtremepape.rs/

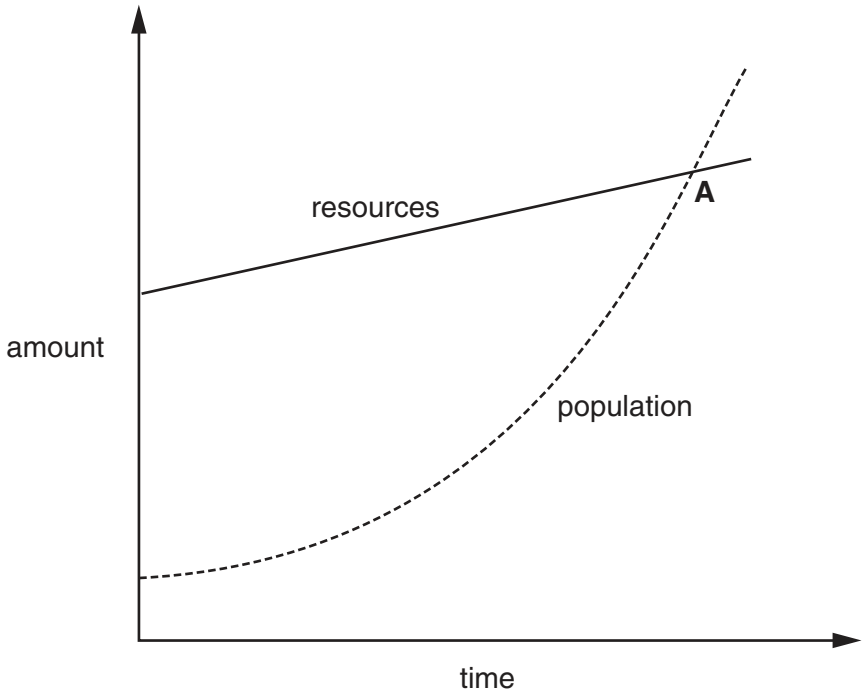

Fig. 4 for Question 4

A model of the relationship between population and resources

https://xtremepape.rs/

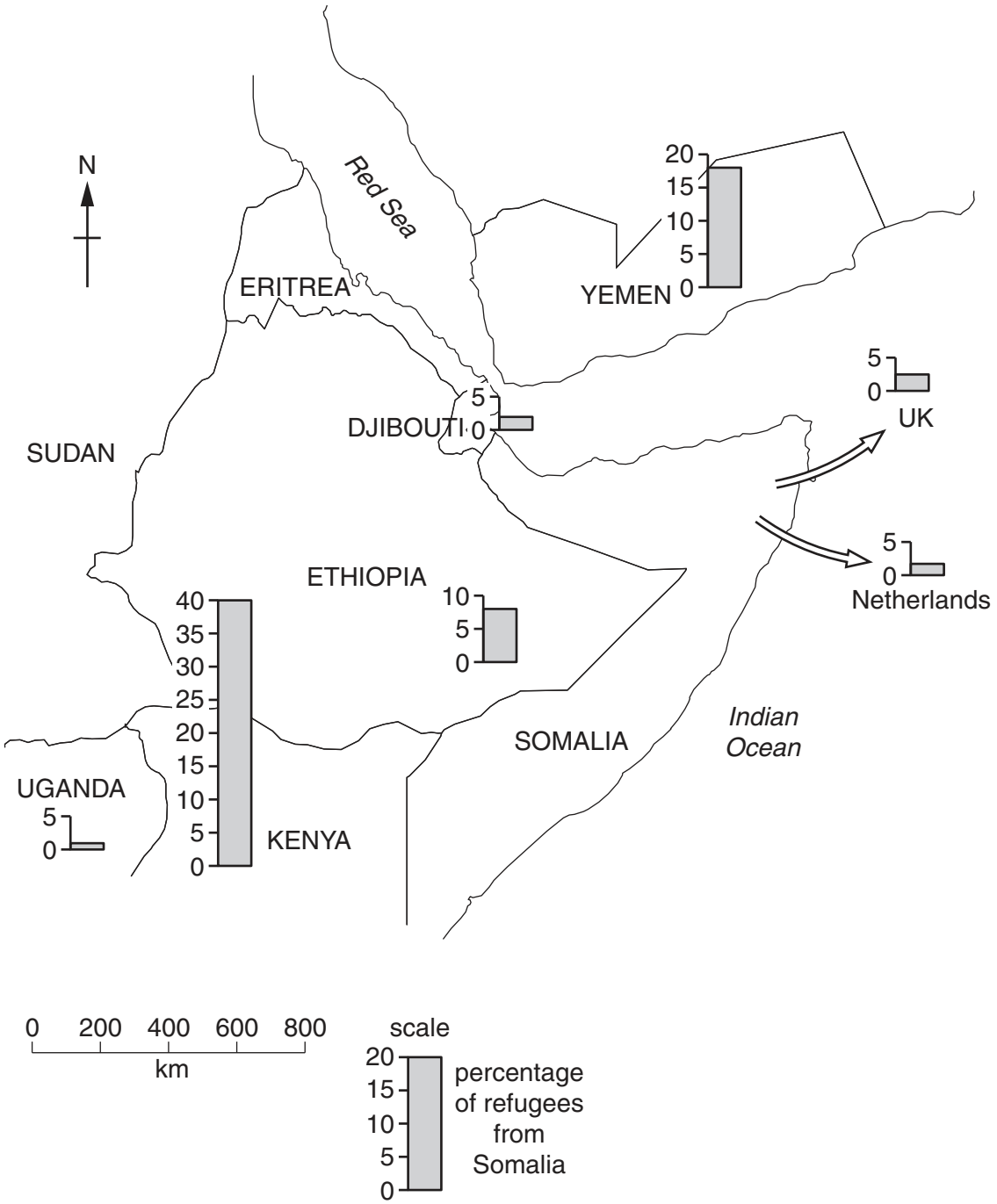

Fig. 5 for Question 5

Main destinations of refugees from Somalia, 2010

https://xtremepape.rs/

Table 1 for Question 6

Selected indicators for households in an inner city area of an MEDC, 2001 and 2011

year	average number of cars per household	percentage of heads of household unemployed	percentage of heads of household with university degree	average number of persons per household
2001	0.8	22	2	4.8
2011	1.6	12	15	3.2

© UCLES 2014

https://xtremepape.rs/

BLANK PAGE

Copyright Acknowledgements:

Question 1 Fig. 1A	© R W Christopherson; *An Introduction to Physical Geography*; 1997.
Question 1 Fig. 1B	Adapted from; © http://www.lakesuperiorstreams.org/understanding/stormwater_hydrology.html.
Question 2 Figs 2A & 2B	Adapted from; © www.faculty.luther.edu/^bernatzr/courses/ES185/Energy%20Budget/framePage.html.
Question 3 Fig. 3	© http://www.mleziva.hostzi.com.

Permission to reproduce items where third-party owned material protected by copyright is included has been sought and cleared where possible. Every reasonable effort has been made by the publisher (UCLES) to trace copyright holders, but if any items requiring clearance have unwittingly been included, the publisher will be pleased to make amends at the earliest possible opportunity.

Cambridge International Examinations is part of the Cambridge Assessment Group. Cambridge Assessment is the brand name of University of Cambridge Local Examinations Syndicate (UCLES), which is itself a department of the University of Cambridge.

© UCLES 2014

https://xtremepape.rs/